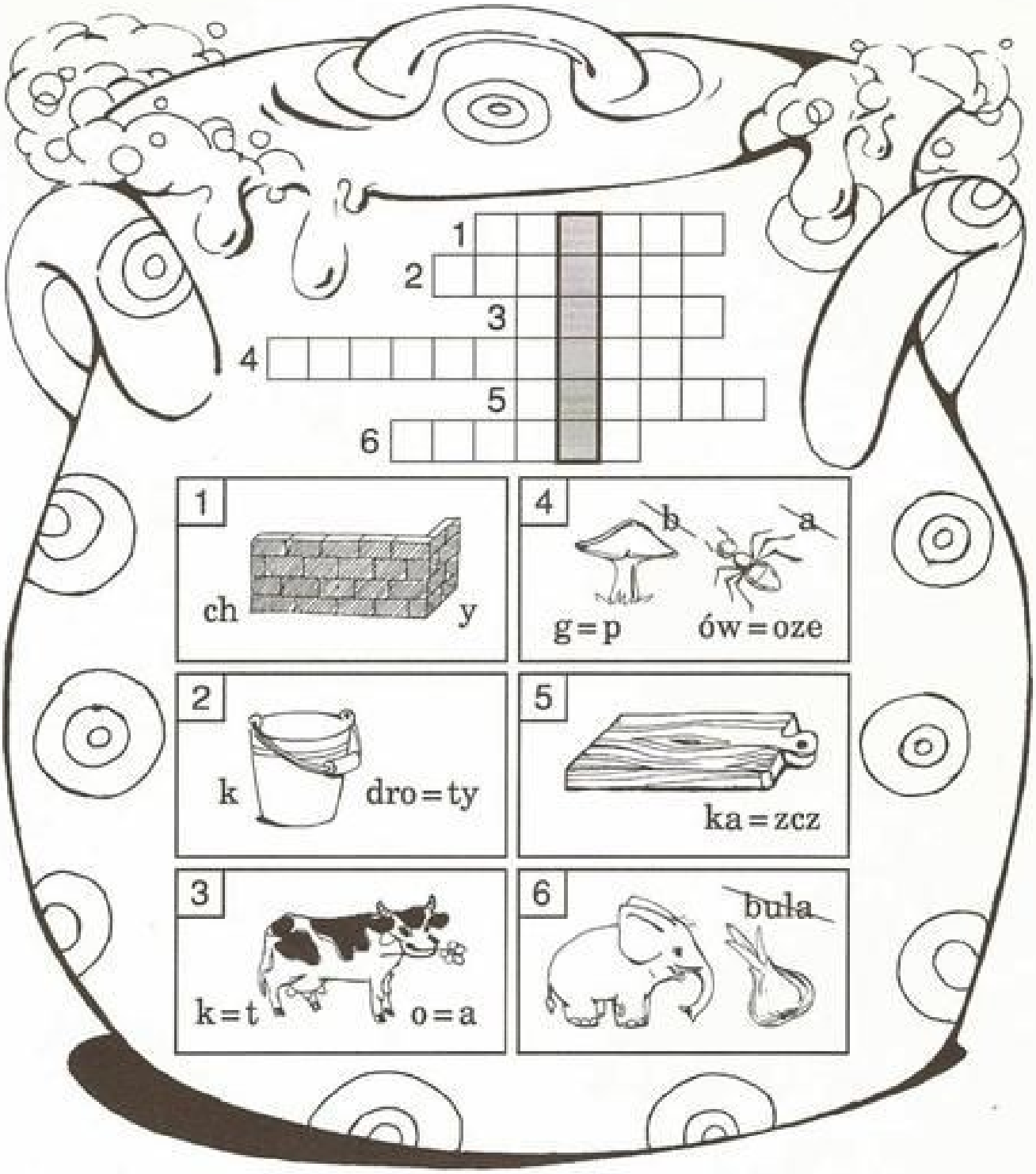

• Rozwiąż rebusy i odgadnięte hasła wpisz do diagramu.